At-Home Investigation

Possible or Impossible

Some of the pictures below show things that are possible (might happen). Some of the pictures show things that are impossible (could not happen).

What could I draw out of the bag?

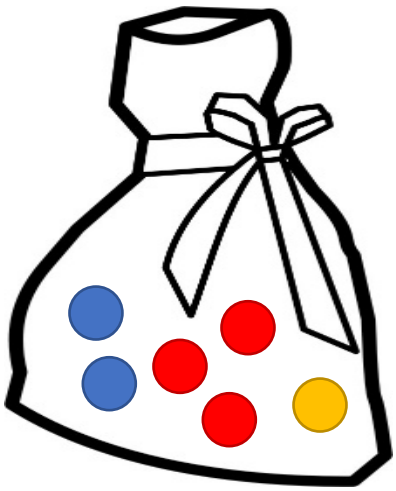

Tick the pictures that are possible to draw out and **cross** the ones that are impossible.

Blue ball

Green ball

Yellow ball

Pink ball

Explain your thinking to an adult.

Tara went to the library

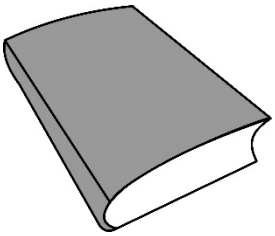

Tick the pictures that are possible and **cross** the ones that are impossible.

1.

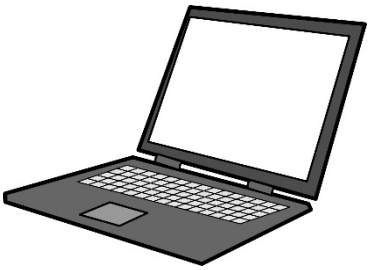

Tara found a book she liked

2.

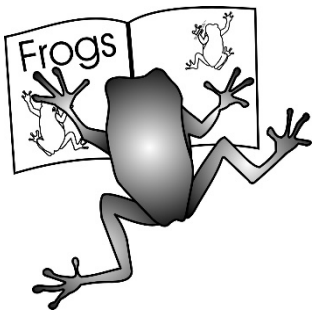

Tara looked up information on the computer

3.

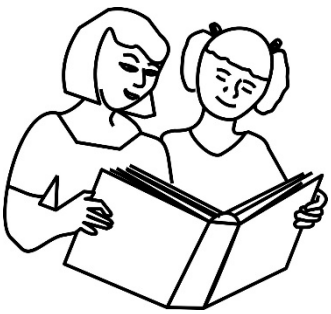

A frog was reading a book

4.

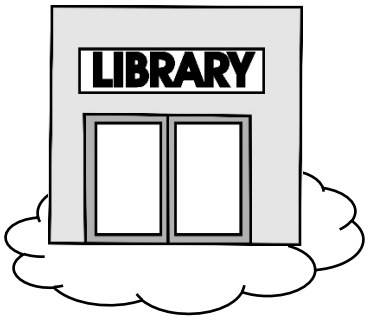

The librarian read a story

5. The library floated off the ground

© Kennedy Press Pty Ltd

Making ten card game

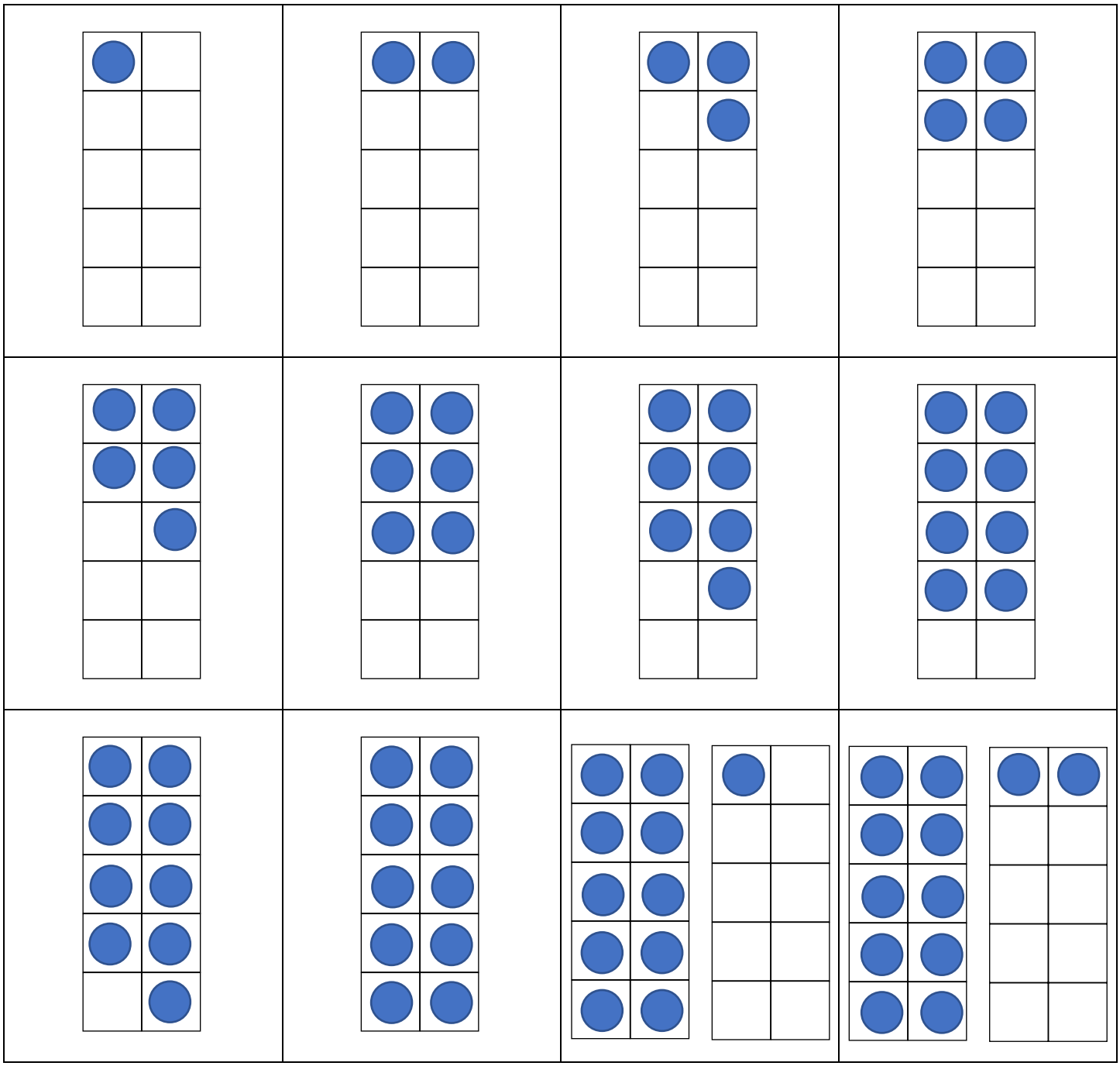

© Kennedy Press Pty Ltd

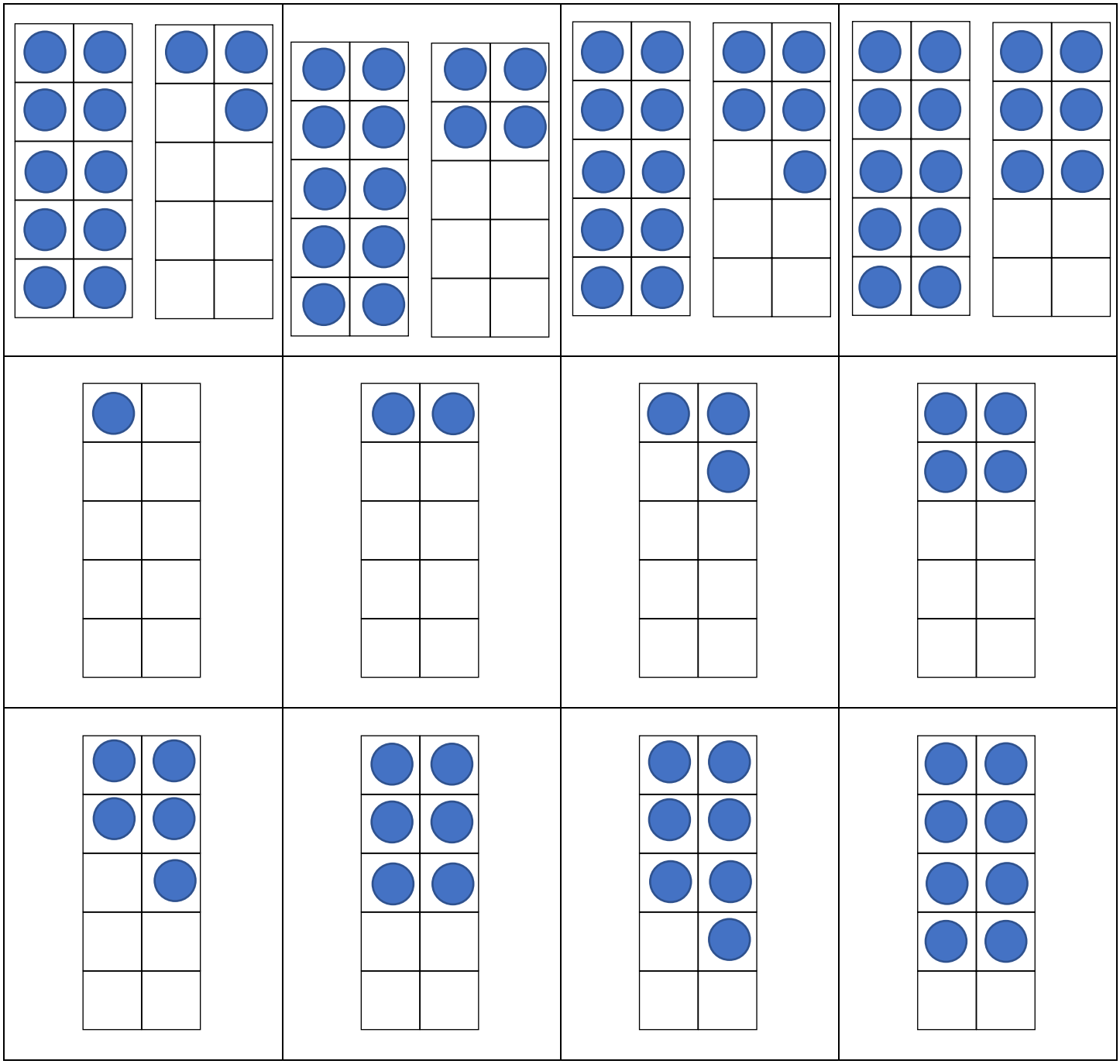

© Kennedy Press Pty Ltd

Application problems

1. Alice is having a picnic in the park with her family on Saturday. She hopes it will be a good day to be outside.

or Draw or write about something that <u>could happen</u> at the picnic.

or Draw or write about something that <u>could not happen</u> at the picnic.

2.

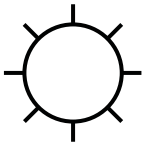

It was a warm sunny day on Saturday for the picnic. What else could the weather have been like?

Draw some other types of weather that would have been <u>possible</u>.

warm and sunny

Interleaved practice to talk about together

Number:

1. Draw 6 counters arranged as a circle.

2.

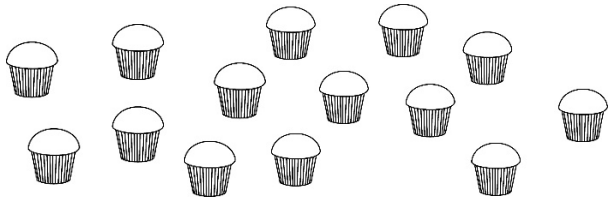

How many cupcakes are there?

3. Write the number of cupcakes above in words: _____

Measurement/Geometry:

4. What is the day and date today?

5. Draw these coins: 50c 20c 10c

6. Draw a ball rolling down a ramp.

Chance/Data:

7. Write something that is impossible, something that is likely, and something that is certain.

© Kennedy Press Pty Ltd For free use in 2020 during the virus pandemic www.backtofrontmaths.com.au

Application problems

1. This domino has 7 dots on it.

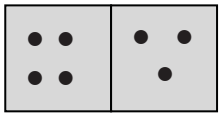

Colour in the other dominoes that have 7 dots.

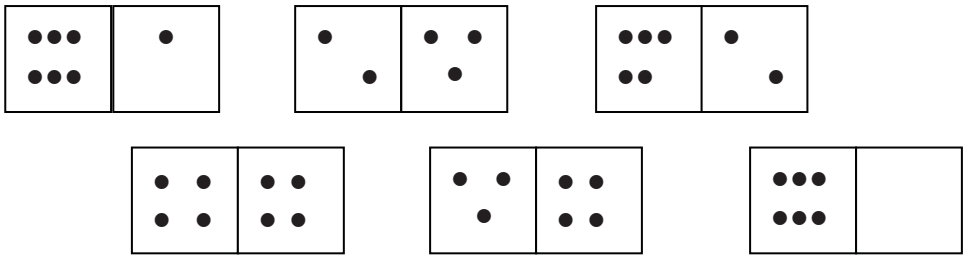

2.

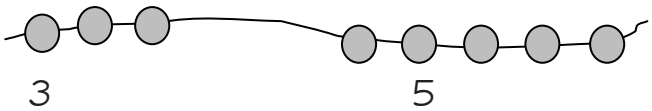

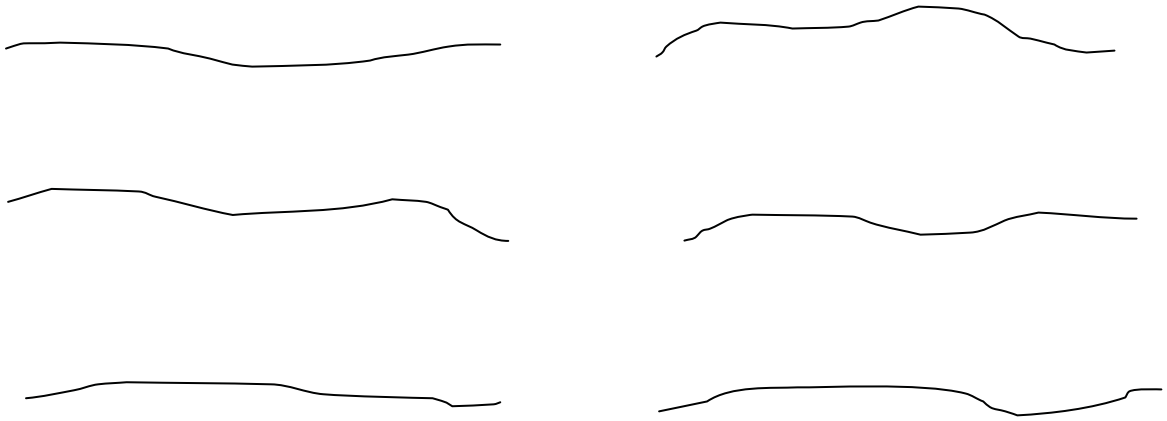

Libby has 8 beads on a piece of string. She moved some beads to each end of the string like this.

Draw 8 beads in different ways on the strings below.

Write the numbers on each end.